CHAPTER 3: MOVEMENT OF SUBSTANCES ACROSS THE PLASMA MEMBRANE

The Effects of Hypotonic, Hypertonic and Isotonic Solutions

1.

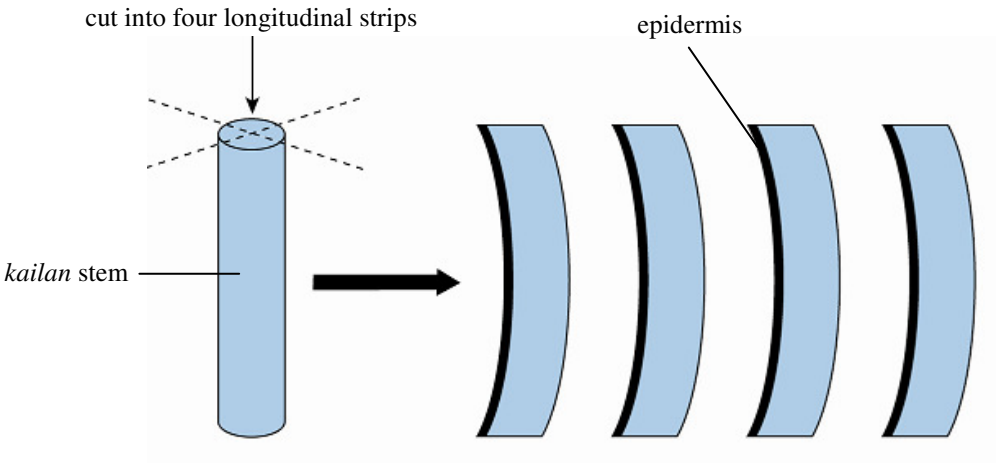

A fresh *kailan* stem was cut into four longitudinal strips in an experiment. The four strips of *kailan* stem curved immediately after being cut.

Which of the following statements explain the phenomenon shown in the diagram?

I The thick epidermal wall does not stretch.
II The inner layer of the stem is more elastic.
III The inner layer of the stem stretches easily.
IV The epidermis has thick cellulose walls which are less elastic.

A I and II only
B III and IV only
C I, III and IV only
D I, II, III and IV

©Sasbadi Sdn. Bhd.

2.

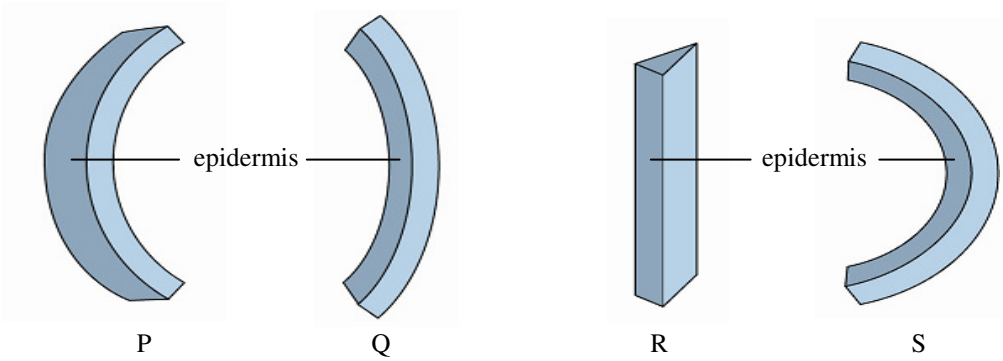

The diagram below shows the results of immersing four strips of *kailan* stem in four solutions, P, Q, R and S, of different concentrations.

Which of the following shows the arrangement of the solutions in ascending order of concentration?

A P, R, Q, S
B Q, O, S, R
C R, Q, P, S
D S, Q, R, P