CHAPTER 5: THE STRAIGHT LINE

Paper 1

1. The coordinates of point G are (4, –2) and the gradient of the straight line GH is –2. The coordinates of point H could be

Clone SPM 2006

A (–1, 6) **C** (–1, 10)
B (–1, 8) **D** (–1, 12)

2.

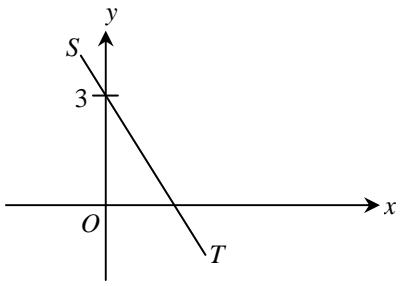

In the diagram, the gradient of the straight line ST is –6.

Clone SPM 2006

Find the x-intercept of the straight line ST.

A $\frac{1}{2}$ **C** 3
B 2 **D** 18

3.

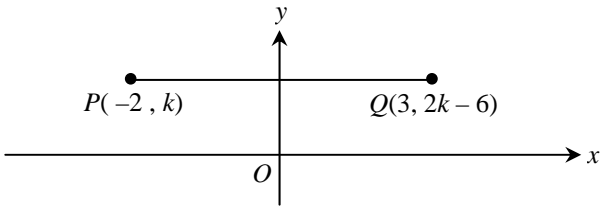

The diagram shows a straight line PQ which is parallel to the x-axis.

The value of k is

A 4 **C** 6
B 5 **D** 7

4. A straight line passes through points $R(0, -3)$ and $T(h, 0)$. Given the gradient of the straight line is $\frac{1}{4}$. Find the value of h.

A –12 **C** $\frac{4}{3}$
B $-\frac{4}{3}$ **D** 12

© Sasbadi Sdn. Bhd.

Paper 2

1.

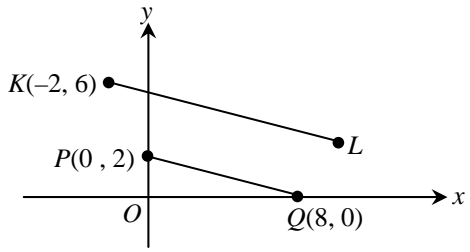

The diagram shows two parallel straight lines, PQ and KL, drawn on a Cartesian plane.

Clone SPM 2006

Find
(a) the equation of the straight line KL,
(b) the x-intercept of the straight line KL.

2.

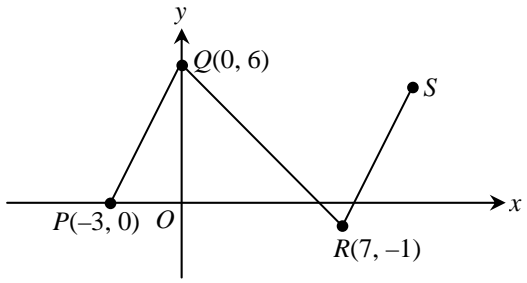

In the diagram, the straight lines PQ and RS are parallel.

Find
(a) the equation of the straight line QR,
(b) the x-intercept of the straight line RS.

3.

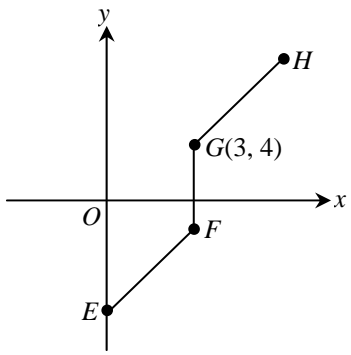

In the diagram, the straight line GF is parallel to the y-axis and the straight line EF is parallel to the straight line GH. The equation of the straight line EF is $y = 2x - 8$.

(a) State the equation of the straight line GF.
(b) Find
  (i) the equation of the straight line GH,
  (ii) the x-intercept of the straight line GH.

4.

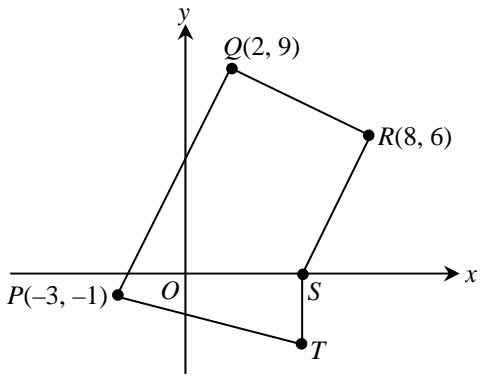

In the diagram, the straight line PQ is parallel to the straight line SR and the straight line ST is parallel to the y-axis.

Find
(a) the equation of the straight line SR,
(b) the x-intercept of the straight line ST.